Wie viele Enten sind es ?

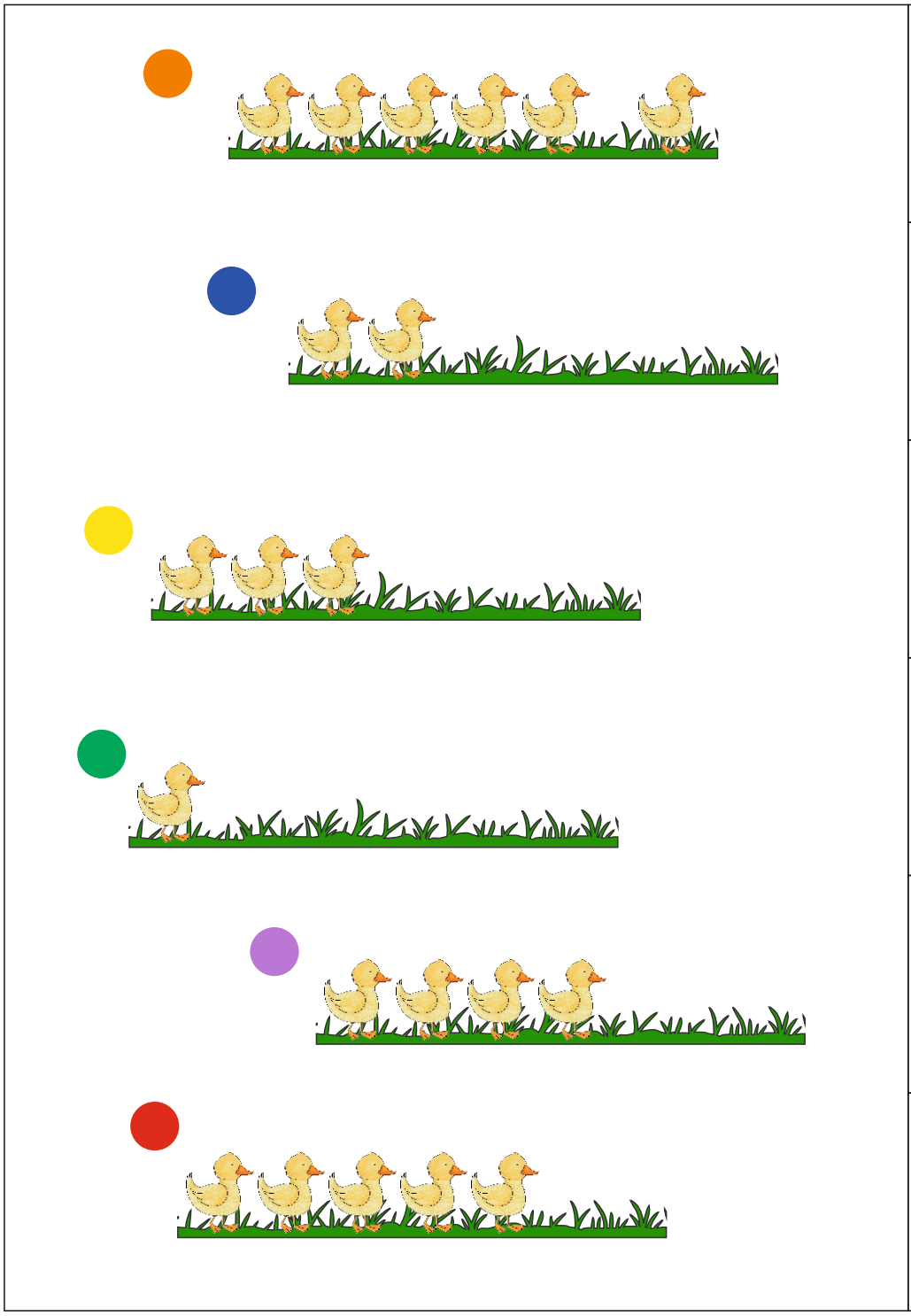

2
6
5
1
4
3

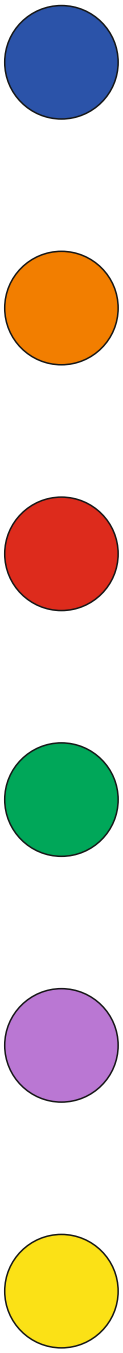

Wie viele Enten sind es ?

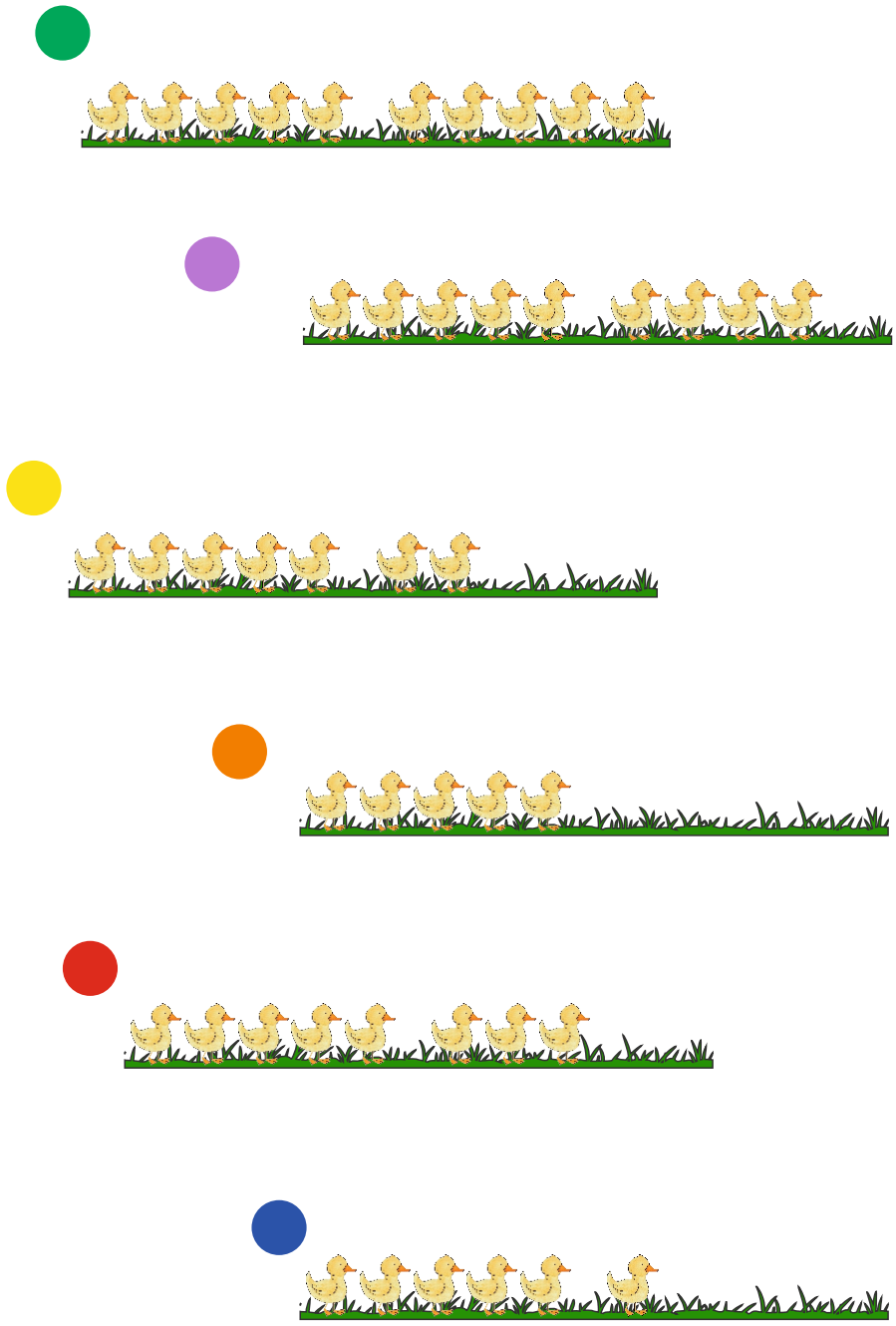

8
6
5
9
7
10

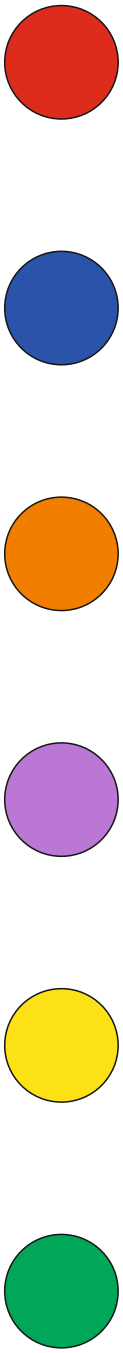

Wie viele Enten sind es ?

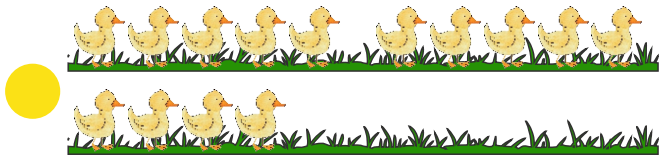

16

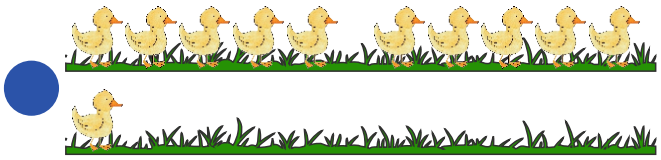

11

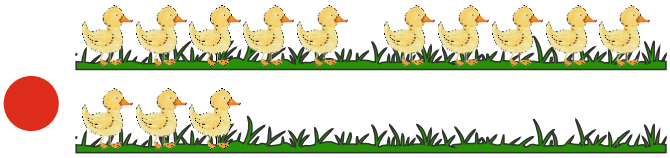

14

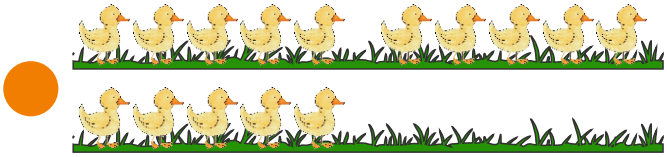

12

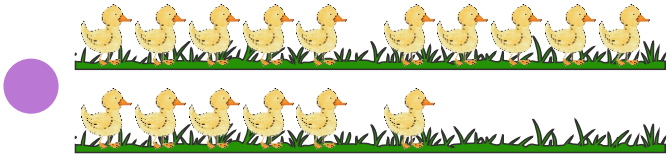

13

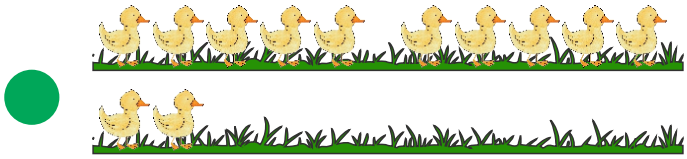

15

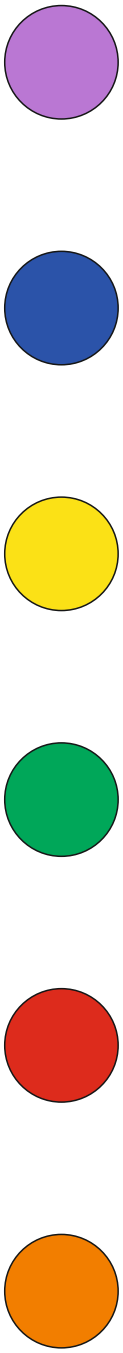

Wie viele Enten sind es ?

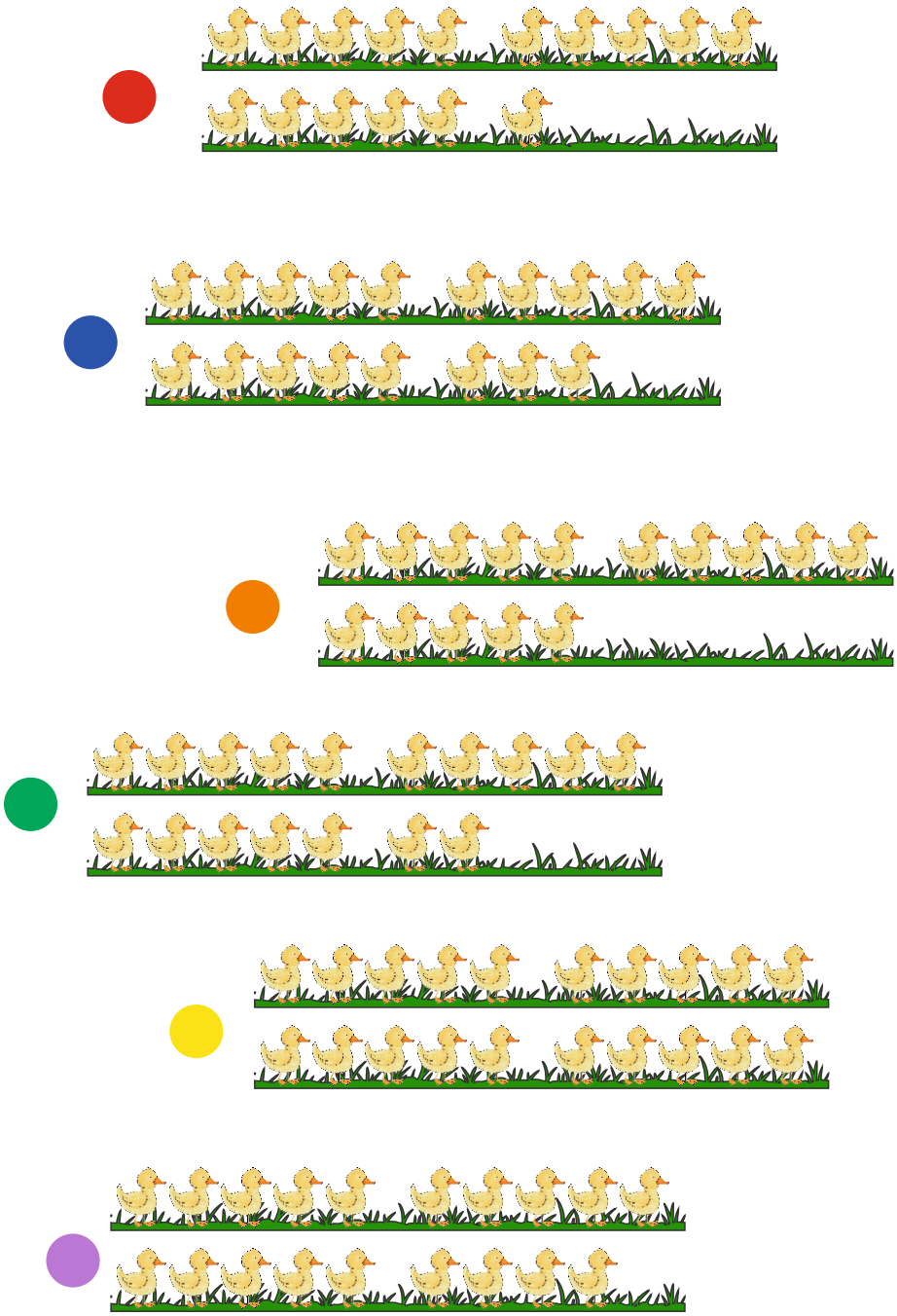

16
17
19
20
18
15

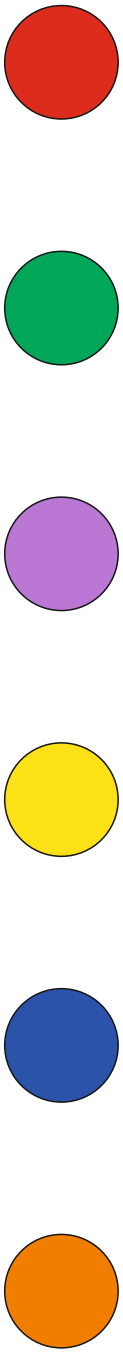

Wie viele Enten sind es ?

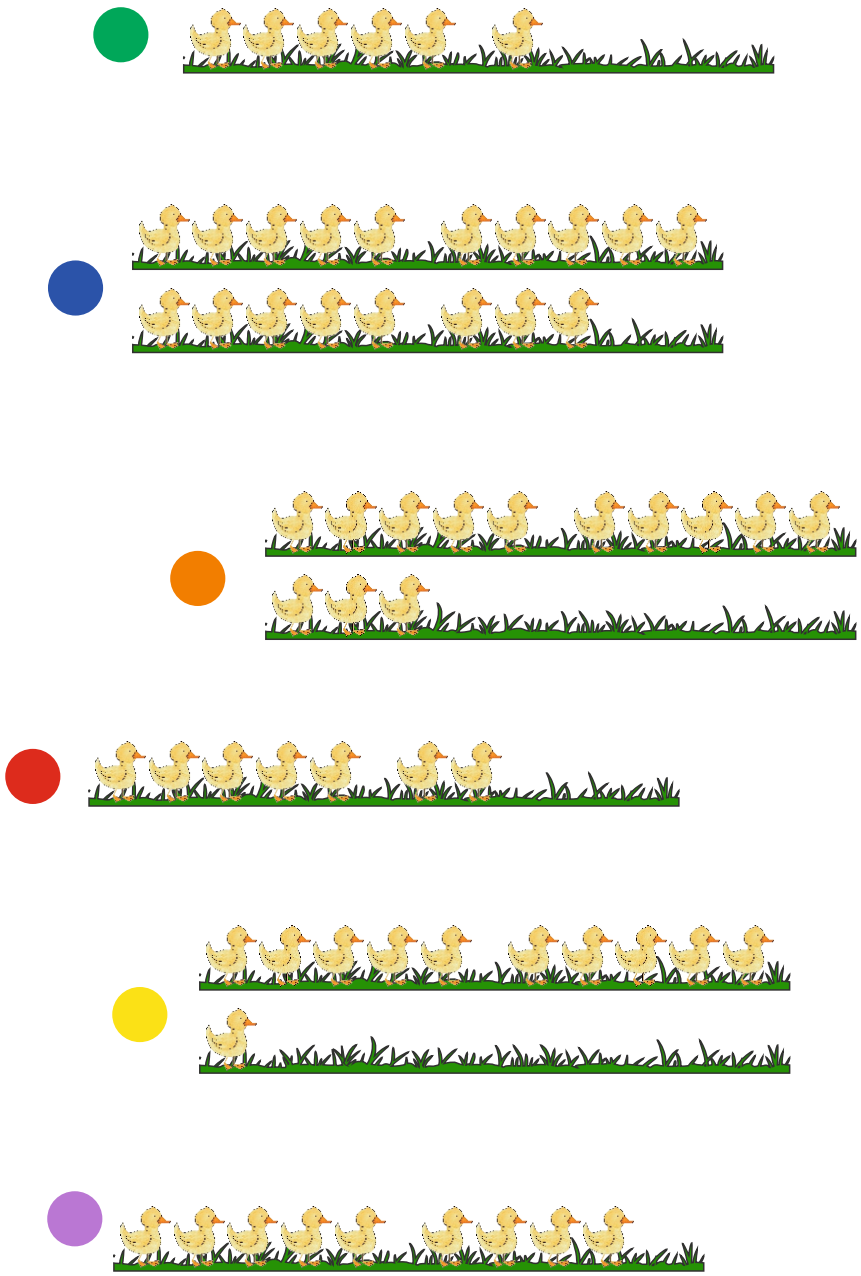

	11
	6
	13
	7
	18
	9

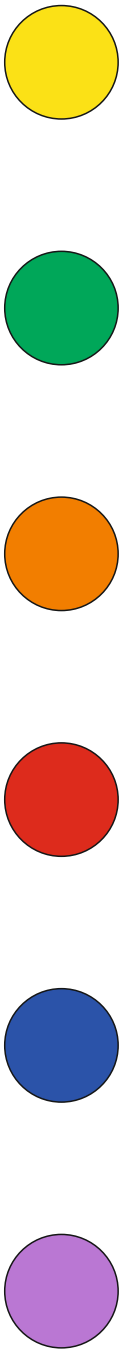

Wie viele Enten sind es ?

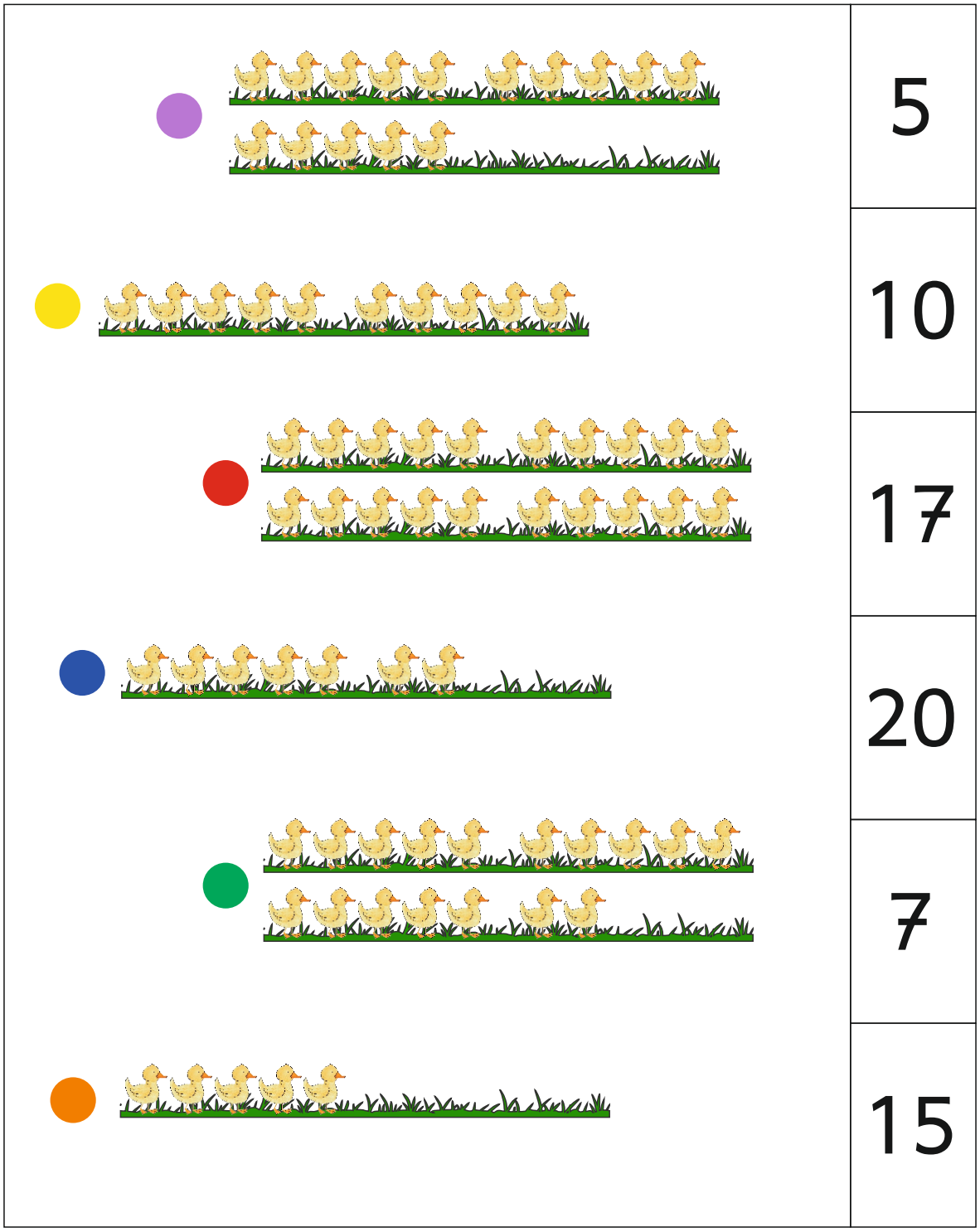

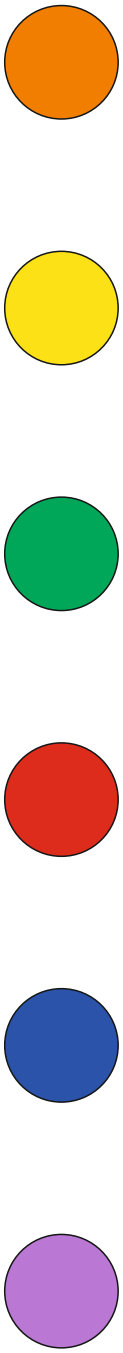